

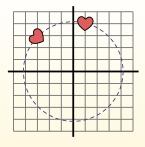
Rotate each shape. Answer as the new coordinates.

 $\theta$  = Angle of Rotation

## **Rotation Formula**

$$x1 = x \times \cos(\theta) - y \times \sin(\theta)$$
  
$$y1 = x \times \sin(\theta) + y \times \cos(\theta)$$

In the example to the right the shape is at coordinates (1,4). Lets find the coordinates if we rotated the shape 60°.



1.  $x1 = 1 \times \cos(60) - 4 \times \sin(60)$ 

$$y1 = 1 \times \sin(60) + 4 \times \cos(60)$$

2. 
$$x1 = 1 \times 0.5 - 4 \times 0.87$$
  
 $y1 = 1 \times 0.87 + 4 \times 0.5$ 

3. 
$$x1 = 0.5 - 3.48$$

$$y1 = 0.87 + 2$$

1. 
$$x1 = -2.98$$
  
 $y1 = 2.87$ 

**Answers** 

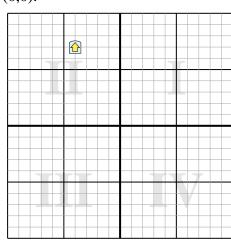
1. \_\_\_\_\_

2

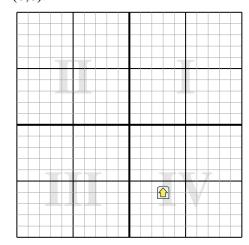
3. \_\_\_\_\_

4. \_\_\_\_\_

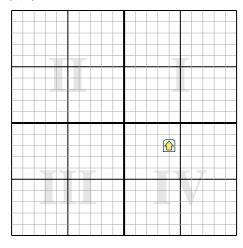
1) Rotate the shape  $91^{\circ}$  around the point (0,0).



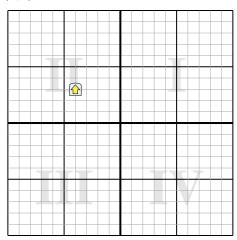
2) Rotate the shape  $-105^{\circ}$  around the point (0,0).



3) Rotate the shape  $248^{\circ}$  around the point (0,0).



4) Rotate the shape  $140^{\circ}$  around the point (0,0).



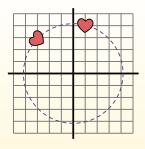
## Rotate each shape. Answer as the new coordinates.

 $\theta$  = Angle of Rotation

## **Rotation Formula**

$$x1 = x \times \cos(\theta) - y \times \sin(\theta)$$
  
$$y1 = x \times \sin(\theta) + y \times \cos(\theta)$$

In the example to the right the shape is at coordinates (1,4). Lets find the coordinates if we rotated the shape 60°.



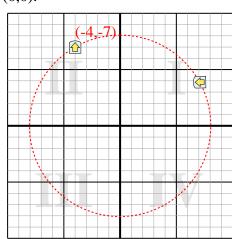
- 1.  $x1 = 1 \times \cos(60) 4 \times \sin(60)$  $y1 = 1 \times \sin(60) + 4 \times \cos(60)$
- 2.  $x1 = 1 \times 0.5 - 4 \times 0.87$  $y1 = 1 \times 0.87 + 4 \times 0.5$
- 3. x1 = 0.5 - 3.48y1 = 0.87 + 2
- x1 = -2.98y1 = 2.87
- 5. Looking at shape, we can see that rotated  $60^{\circ}$  it is at (-2.98, 2.87).

**Answers** 

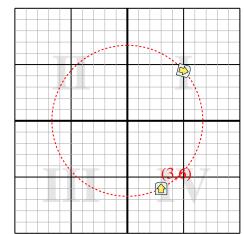
- (7.1,3.9)

- (5,0.3)

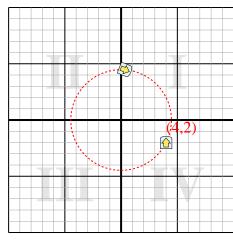
Rotate the shape 91° around the point (0,0).



Rotate the shape -105° around the point (0,0).



Rotate the shape 248° around the point (0,0).



Rotate the shape 140° around the point (0,0).

